Name: _____

Fractions

Tell what fraction of each shape is shaded.

a.

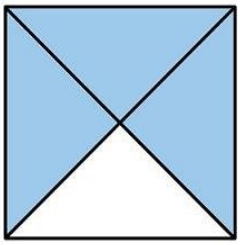

b.

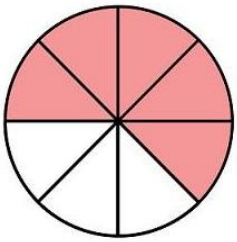

c.

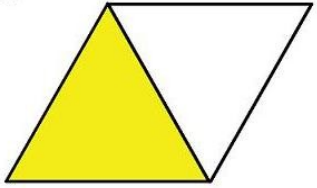

d.

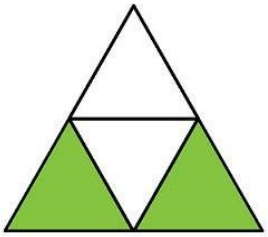

e.

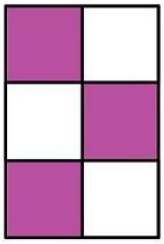

f.

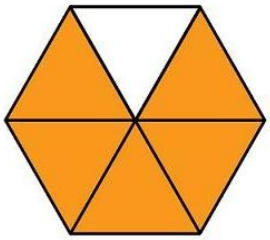

g.

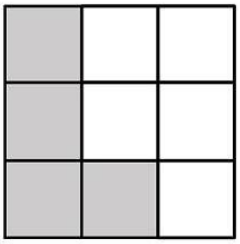

h.

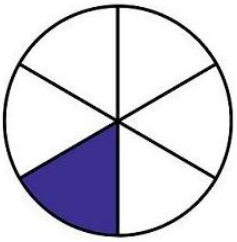

i.

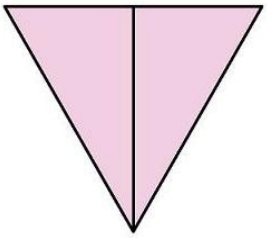

j.

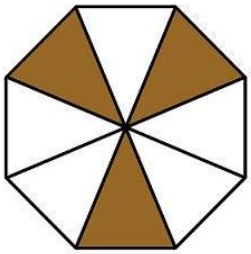

k.

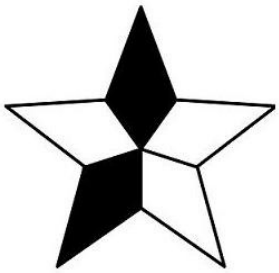

l.

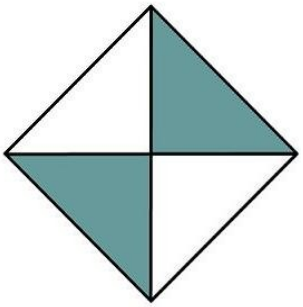